Intervals Worksheet 3

Name_____

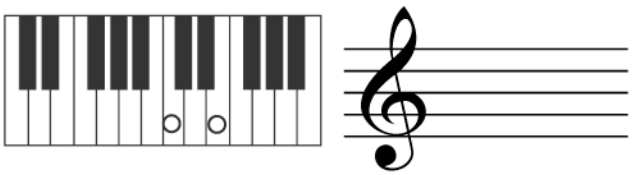

Interval 1 low note____ high note_____

distance between notes_____ half steps

name of interval_____

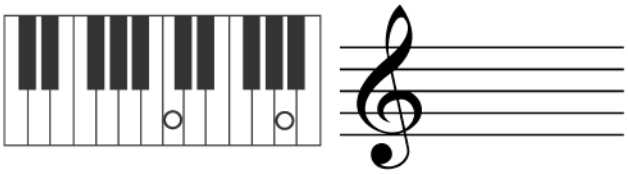

Interval 2 low note____ high note_____

distance between notes_____ half steps

name of interval_____

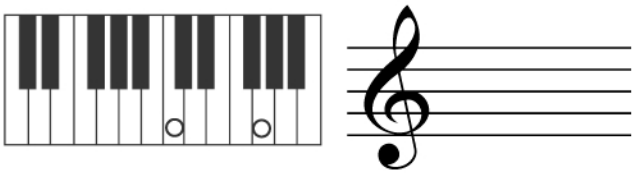

Interval 3 low note____ high note_____

distance between notes_____ half steps

name of interval_____

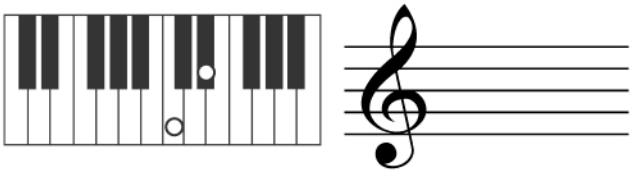

Interval 4 low note____ high note_____

distance between notes_____ half steps

name of interval_____

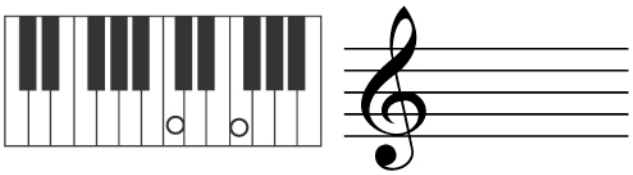

Interval 5 low note____ high note_____

distance between notes_____ half steps

name of interval_____

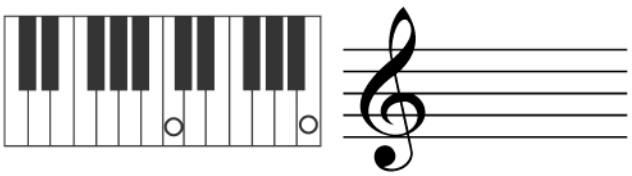

Interval 6 low note____ high note_____

distance between notes_____ half steps

name of interval_____

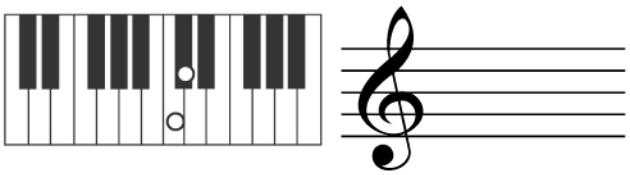

Interval 7 low note____ high note_____

distance between notes_____ half steps

name of interval_____

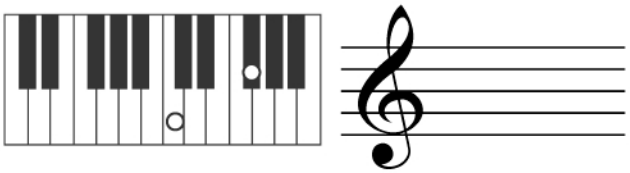

Interval 8 low note____ high note_____

distance between notes_____ half steps

name of interval_____

Score